MATHS

1.

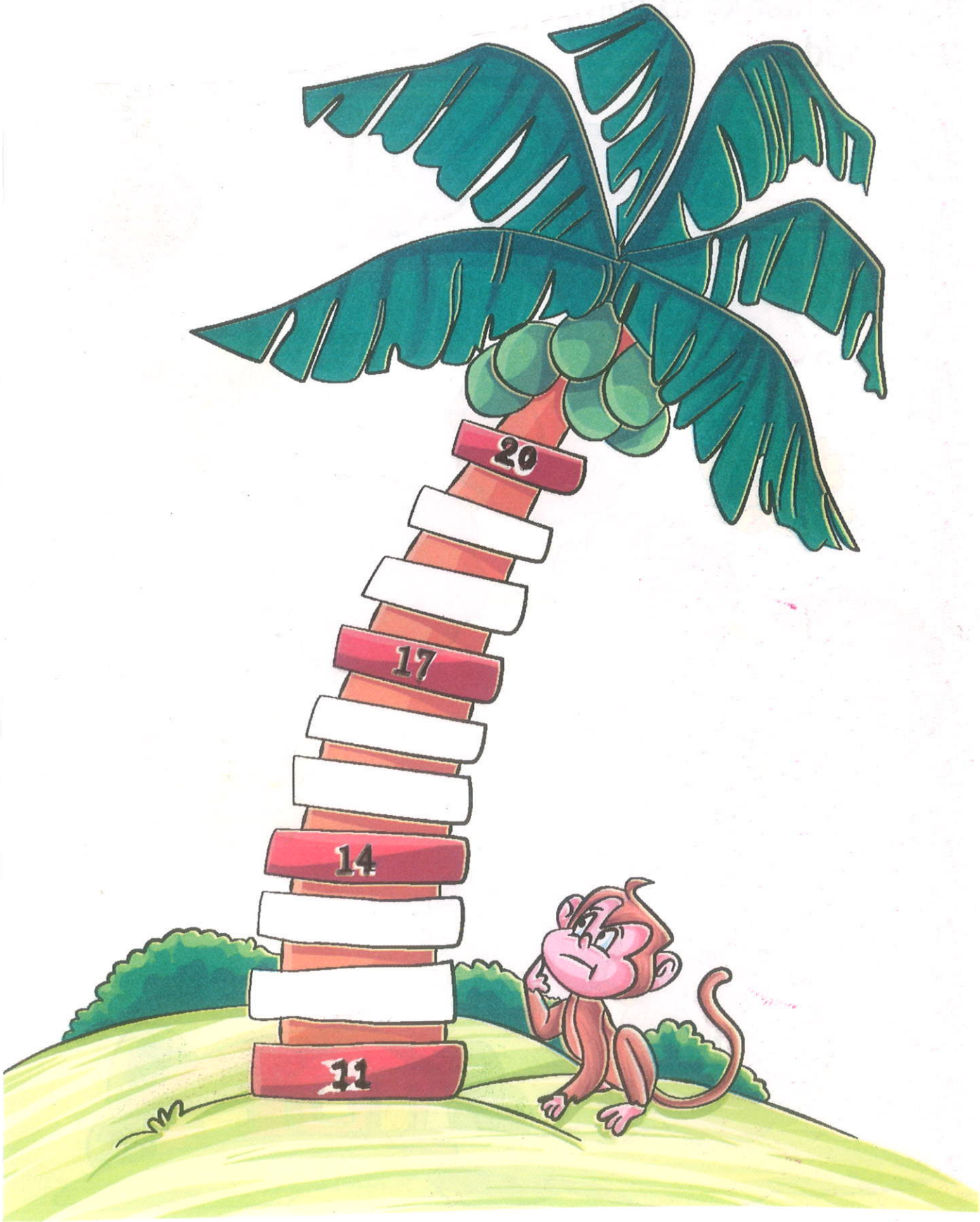

Complete the series of R. counting and help the Micku monkey to climb and reach the coconut.

2 What comes:-

Before	Between	After
◯ 12	13 ◯ 15	14 ◯
◯ 16	16 ◯ 18	12 ◯
◯ 15	14 ◯ 16	10 ◯
◯ 18	11 ◯ 13	15 ◯
◯ 20	18 ◯ 20	18 ◯

5.

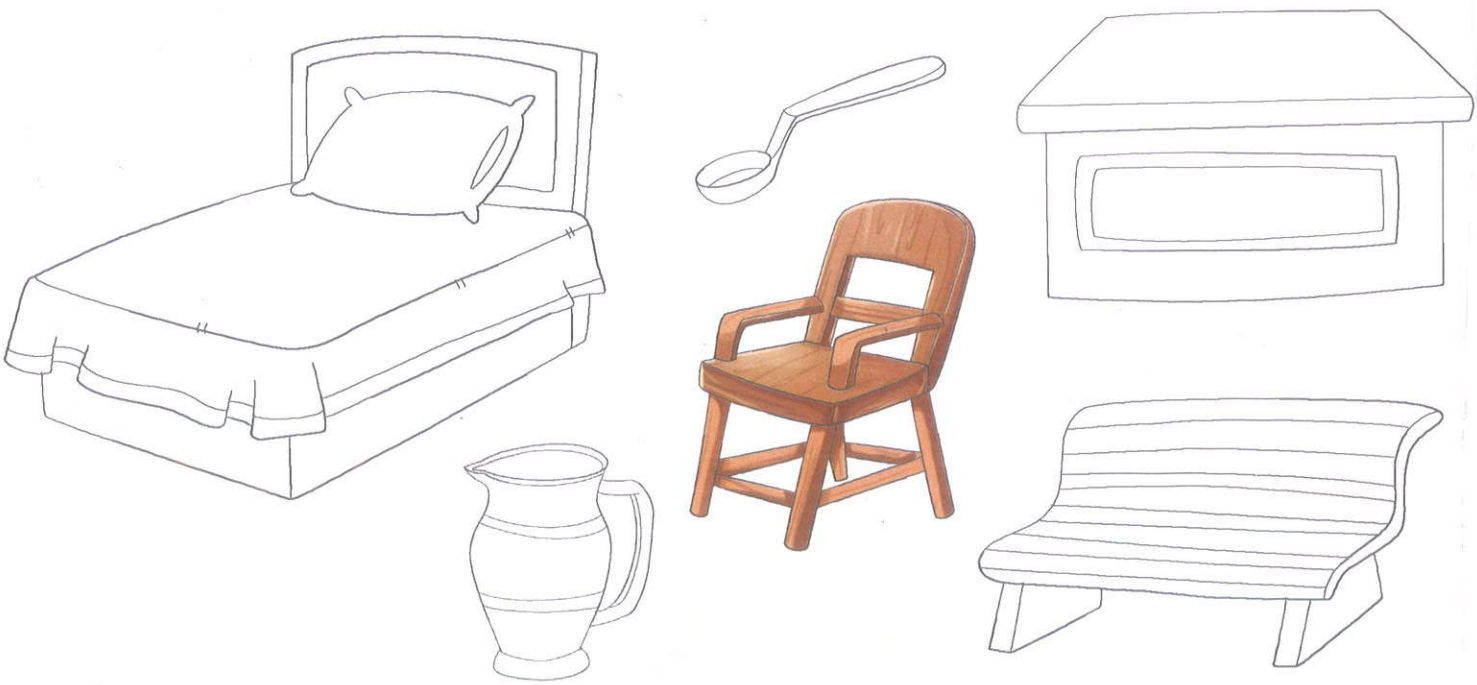

Colour the object which are bigger than chair.

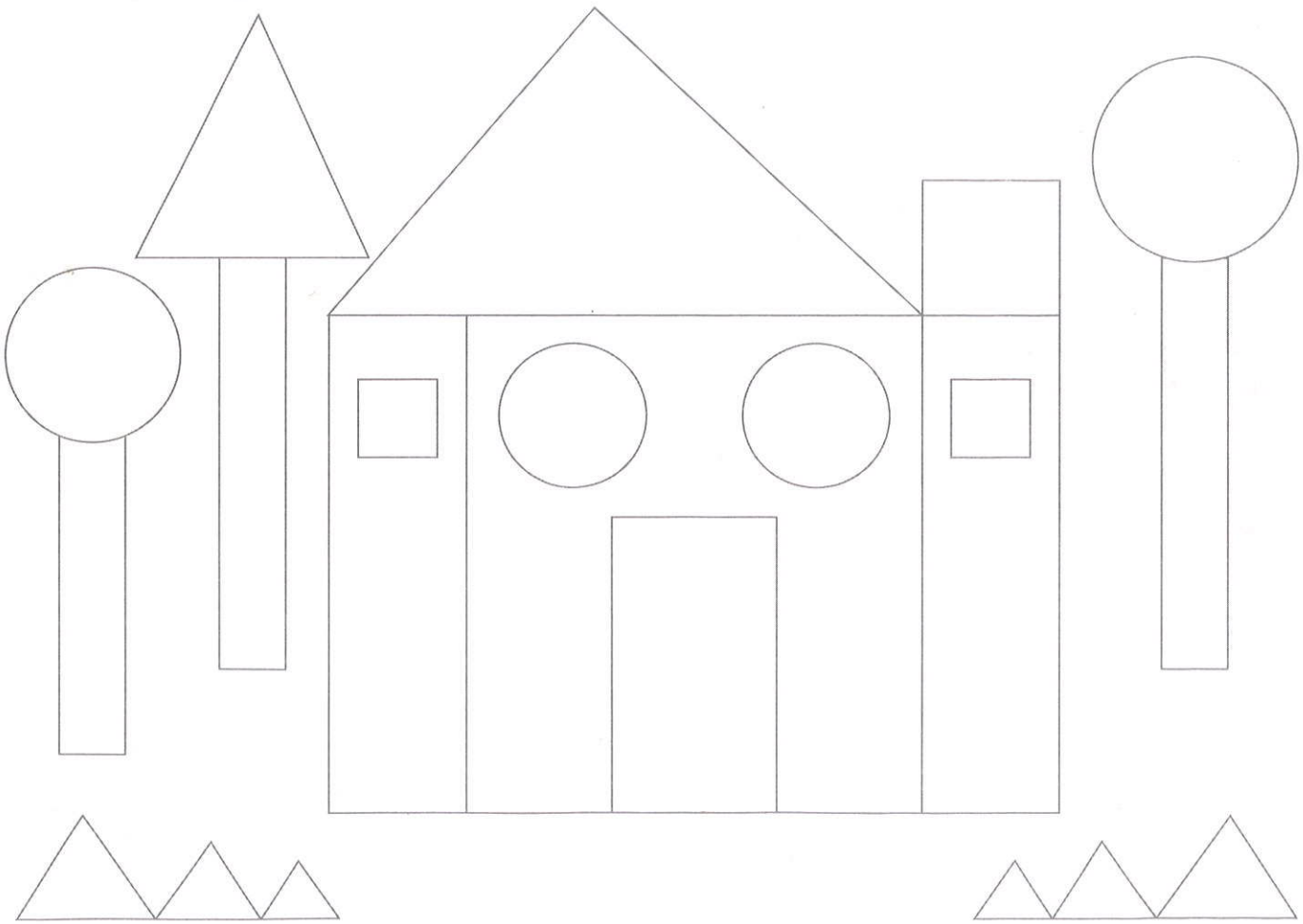

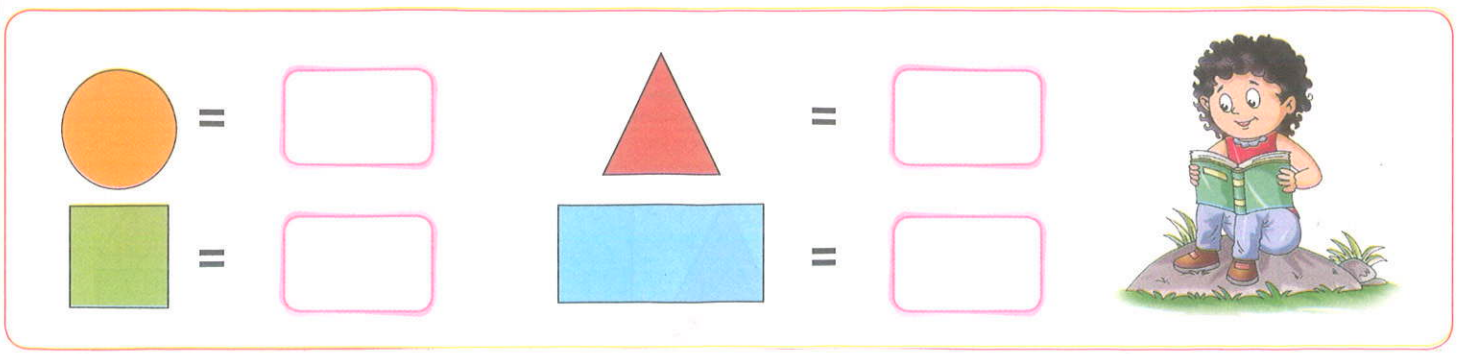

4 Colour the different shapes as given and also write their number in the given boxes :-

Circle - Red

Square - Yellow

Triangle - Green

Rectangle - Blue