MATHS

Write 10-1 backwards.

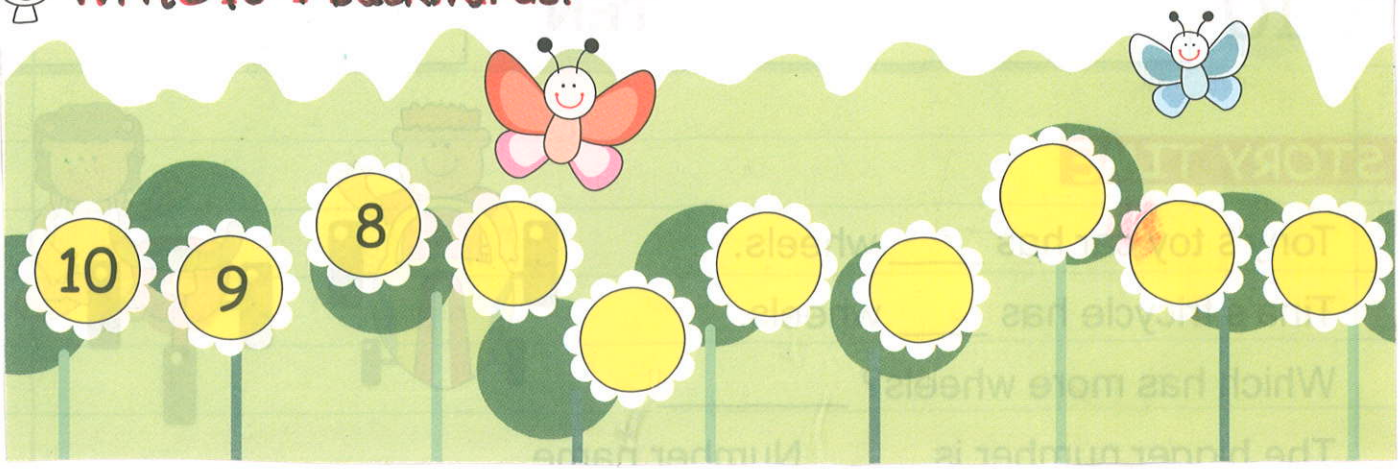

Count the dots (•) and write each number.

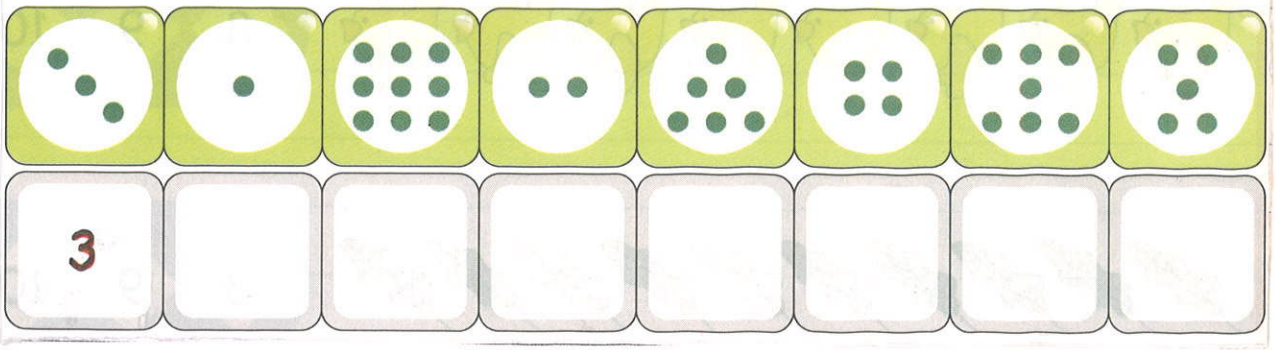

Join the dots to make different shapes. Colour them.

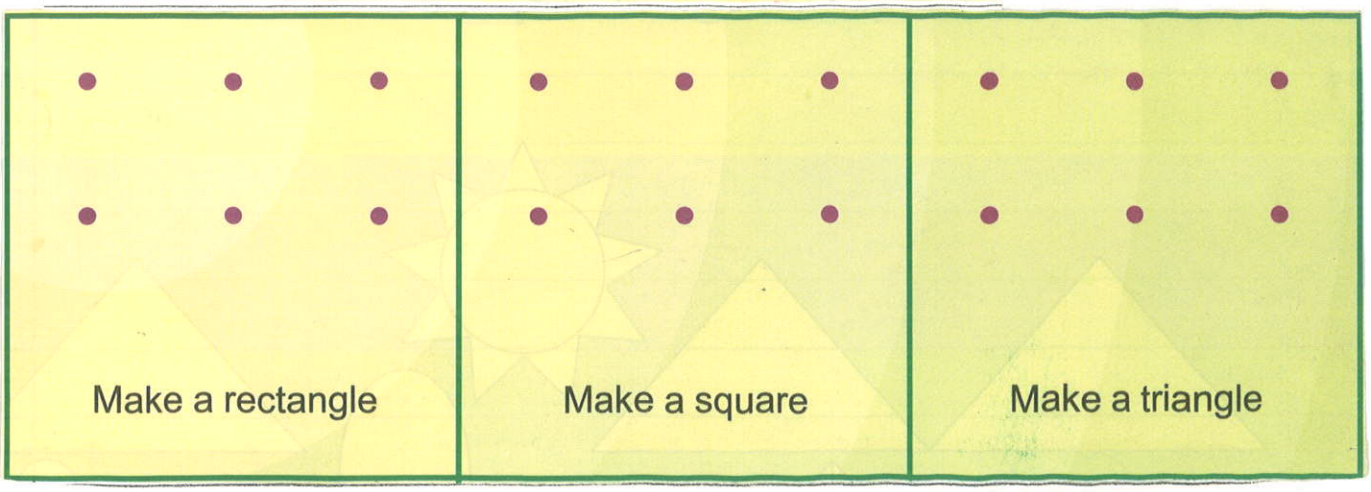

Write the number after.

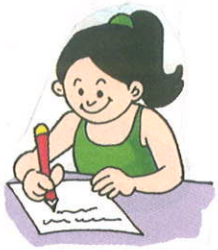

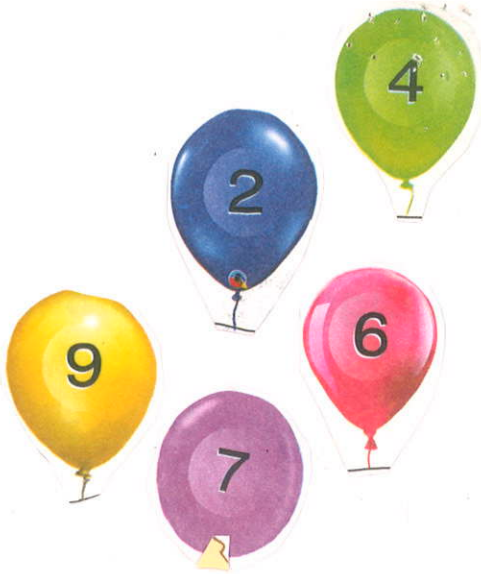

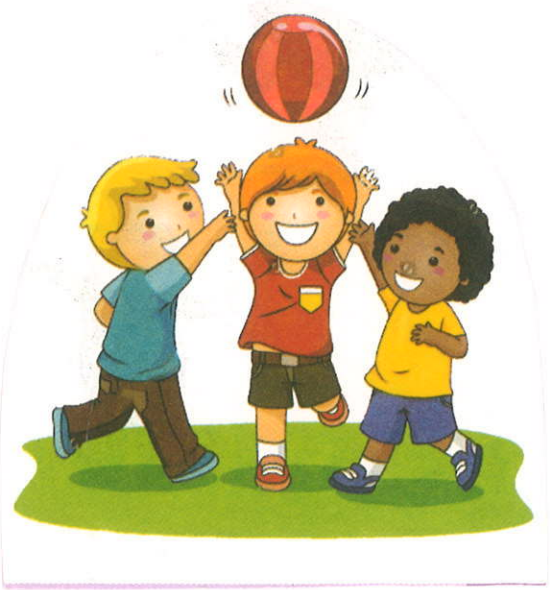

26	
19	
25	
27	
13	

Write the number before.

	14
	17
	10
	8
	15

Write the number between.

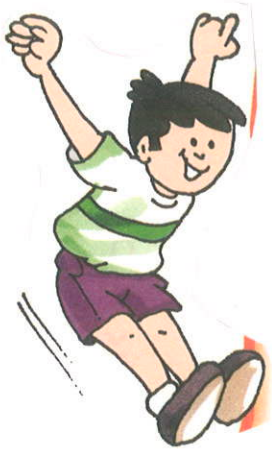

23		25
8		10
16		18
24		26
11		13